UNIVERSITY OF CAMBRIDGE INTERNATIONAL EXAMINATIONS
General Certificate of Education Advanced Subsidiary Level and Advanced Level

GEOGRAPHY **9696/32**

Paper 3 Advanced Human Options **May/June 2011**

INSERT

1 hour 30 minutes

READ THESE INSTRUCTIONS FIRST

This Insert contains all the Figures and the Photographs referred to in the questions.

This document consists of **5** printed pages and **3** blank pages.

IB11 06_9696_32_INSERT/RP
© UCLES 2011

UNIVERSITY of CAMBRIDGE
International Examinations

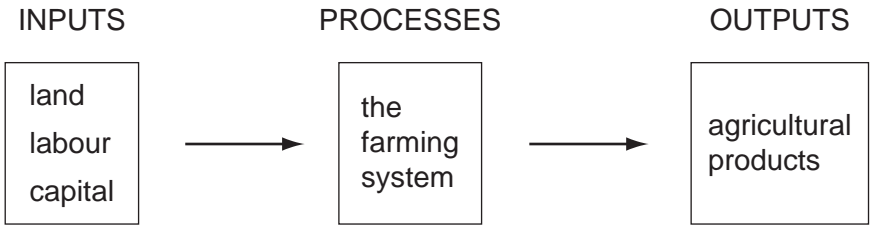

Fig. 1 for Question 1

Simple agricultural system

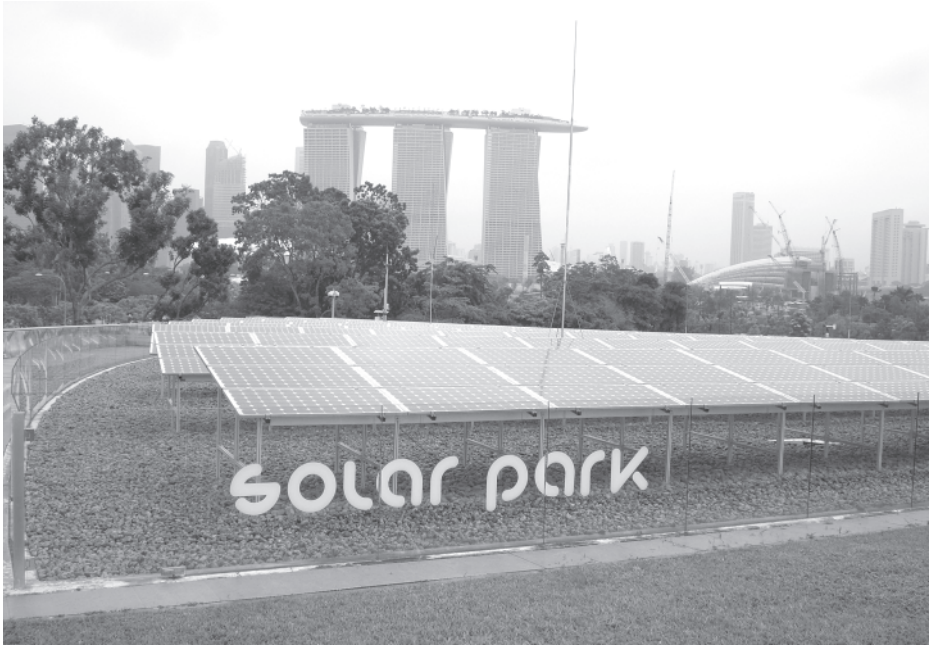

Photographs A and B for Question 3

Marina Barrage, Singapore, 2010

The building's rooftop solar park

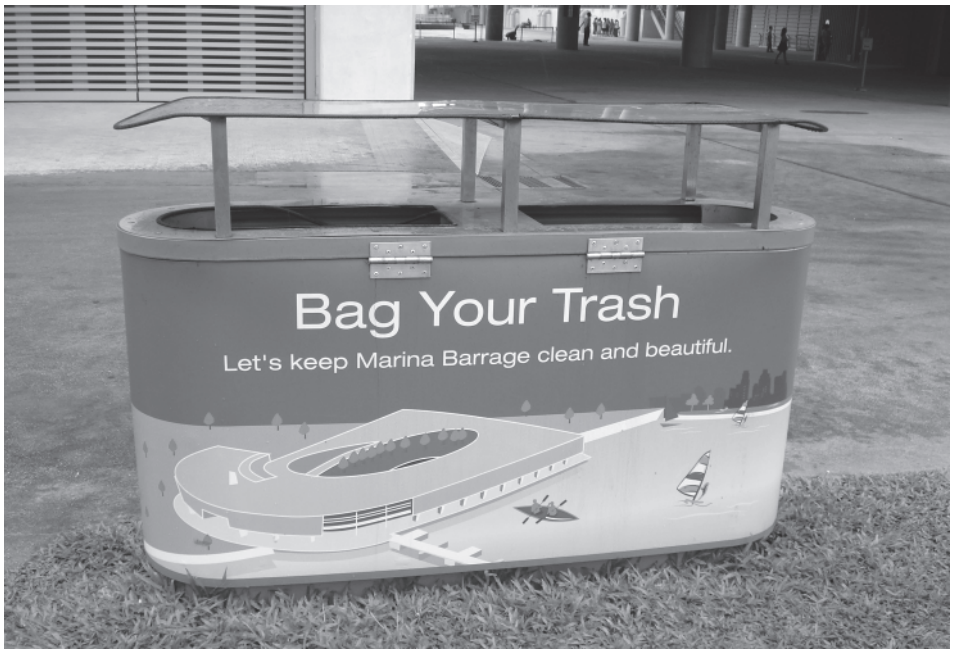

Photograph A

Rubbish bin near the entrance

Photograph B

Fig. 2 for Question 6

A life cycle model of the development of resorts and tourist destinations

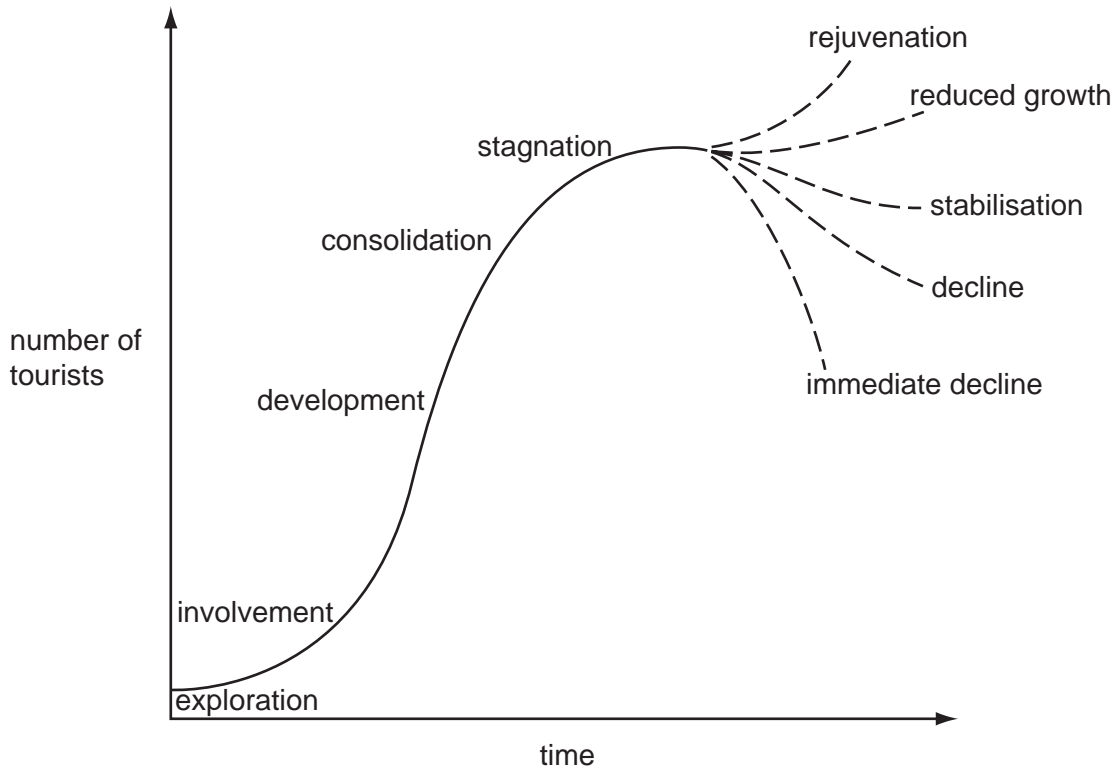

Fig. 3 for Question 8

Income poverty* in Vietnam, by province, 2008

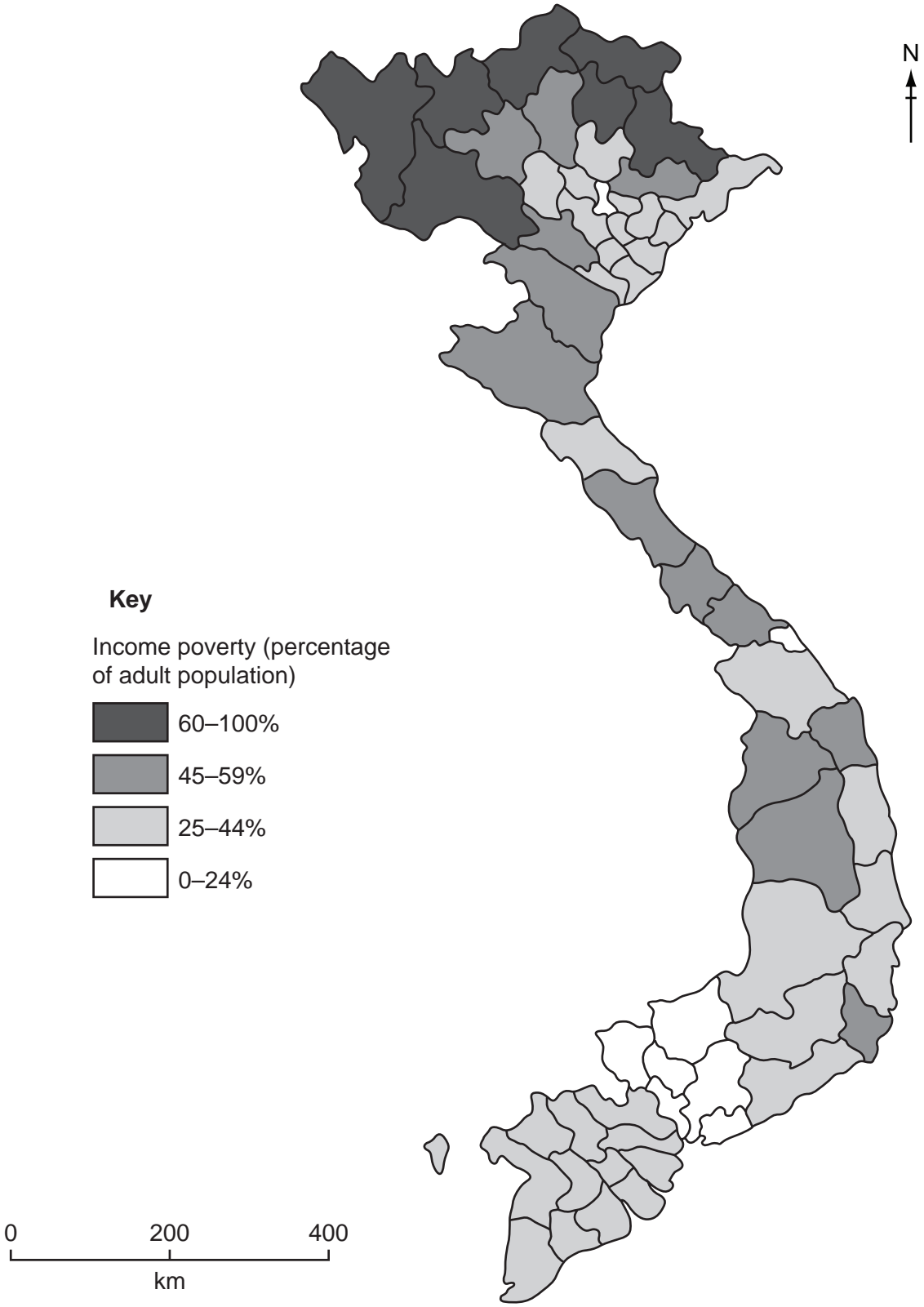

* Income poverty means the percentage of adults who cannot afford the recommended minimum daily amount of food.

BLANK PAGE

BLANK PAGE

BLANK PAGE

Permission to reproduce items where third-party owned material protected by copyright is included has been sought and cleared where possible. Every reasonable effort has been made by the publisher (UCLES) to trace copyright holders, but if any items requiring clearance have unwittingly been included, the publisher will be pleased to make amends at the earliest possible opportunity.

University of Cambridge International Examinations is part of he Cambridge Assessment Group. Cambridge Assessment is the brand name of University of Cambridge Local Examinations Syndicate (UCLES), which is itself a department of the University of Cambridge.

© UCLES 2011